Parallelograms 3
Geometry

Find the measure of each angle

1)

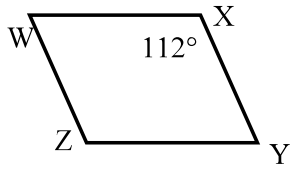


2)

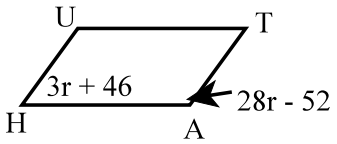


Find the perimeter of each parallelogram.

3) P=

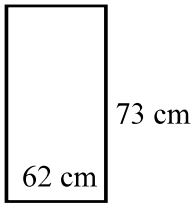


4) P=

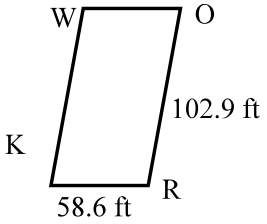


Find the lengths of each side of the parallelograms

6)

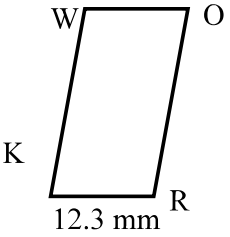

P= 54 m

7)

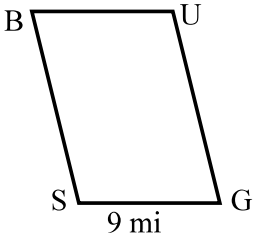

P= 44 1/3 mi

7)

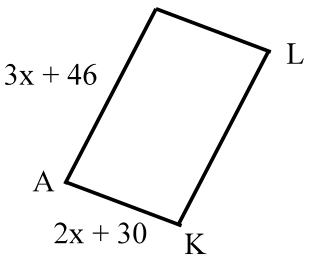

P= 32 m

8)

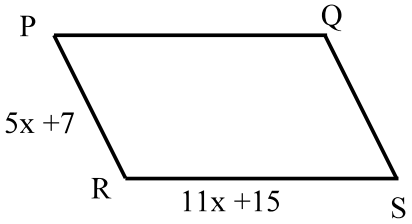

P= 12 ft